UNIVERSITY OF CAMBRIDGE INTERNATIONAL EXAMINATIONS
General Certificate of Education Advanced Subsidiary Level and Advanced Level

GEOGRAPHY **9696/21**

Paper 2 Advanced Physical Options **October/November 2009**

INSERT

1 hour 30 minutes

READ THESE INSTRUCTIONS FIRST

This Insert contains all the Figures and the Photograph referred to in the questions.

This document consists of **4** printed pages.

IB09 11_9696_21_INSERT/3RP
© UCLES 2009

UNIVERSITY of CAMBRIDGE
International Examinations

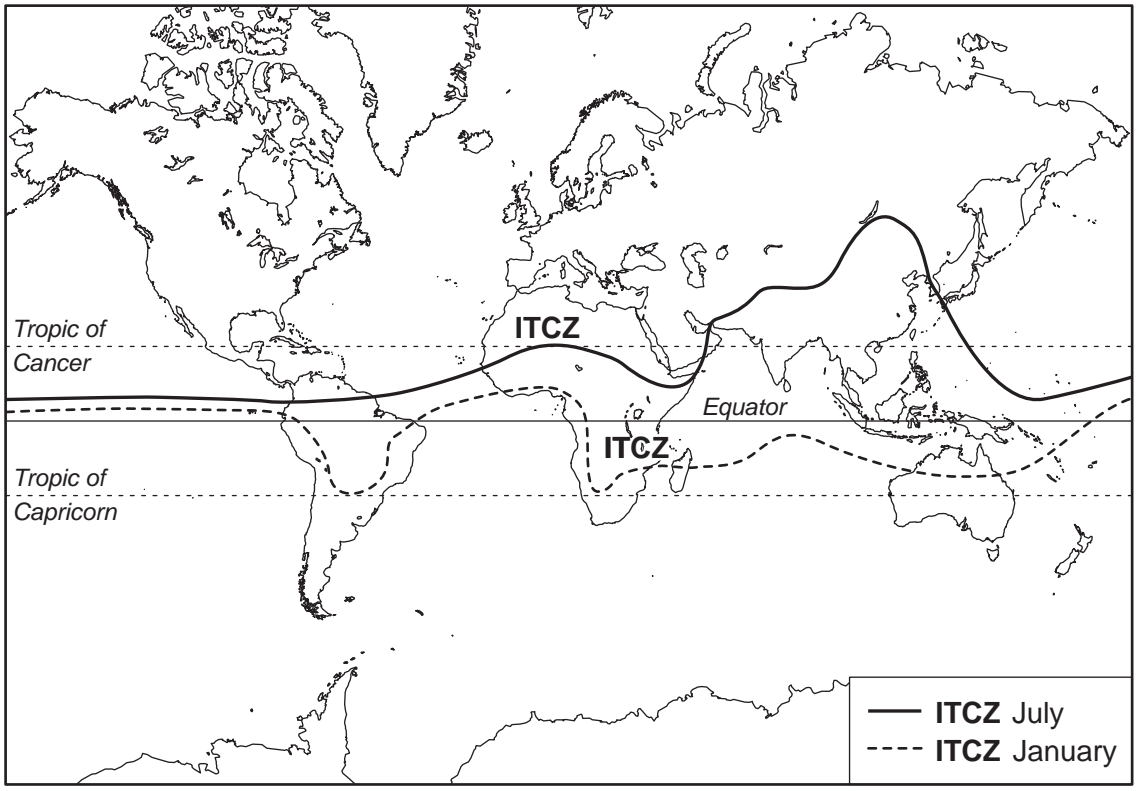

Fig. 1 for Question 2

Average position of the ITCZ in July and January

Figs 2A and 2B for Question 4

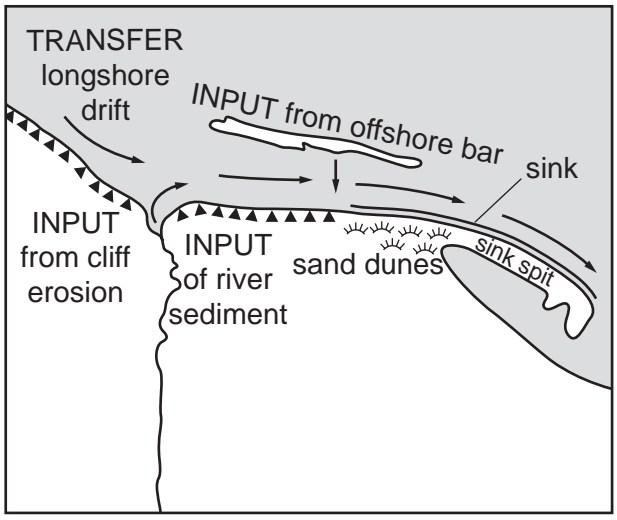

Fig. 2A Undisturbed sediment cell

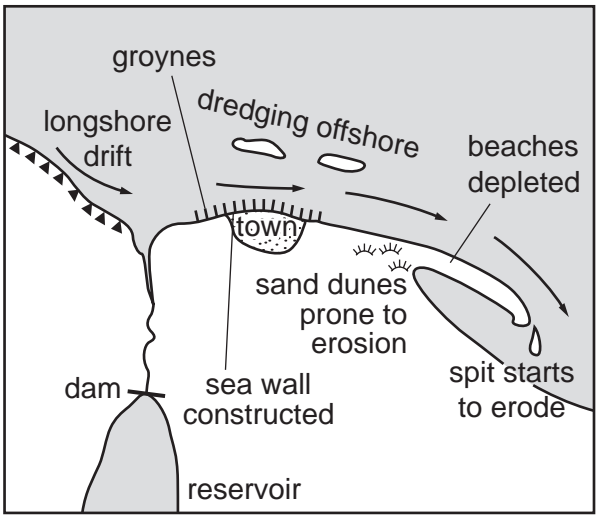

Fig. 2B Disturbed sediment cell

Fig. 3 for Question 6

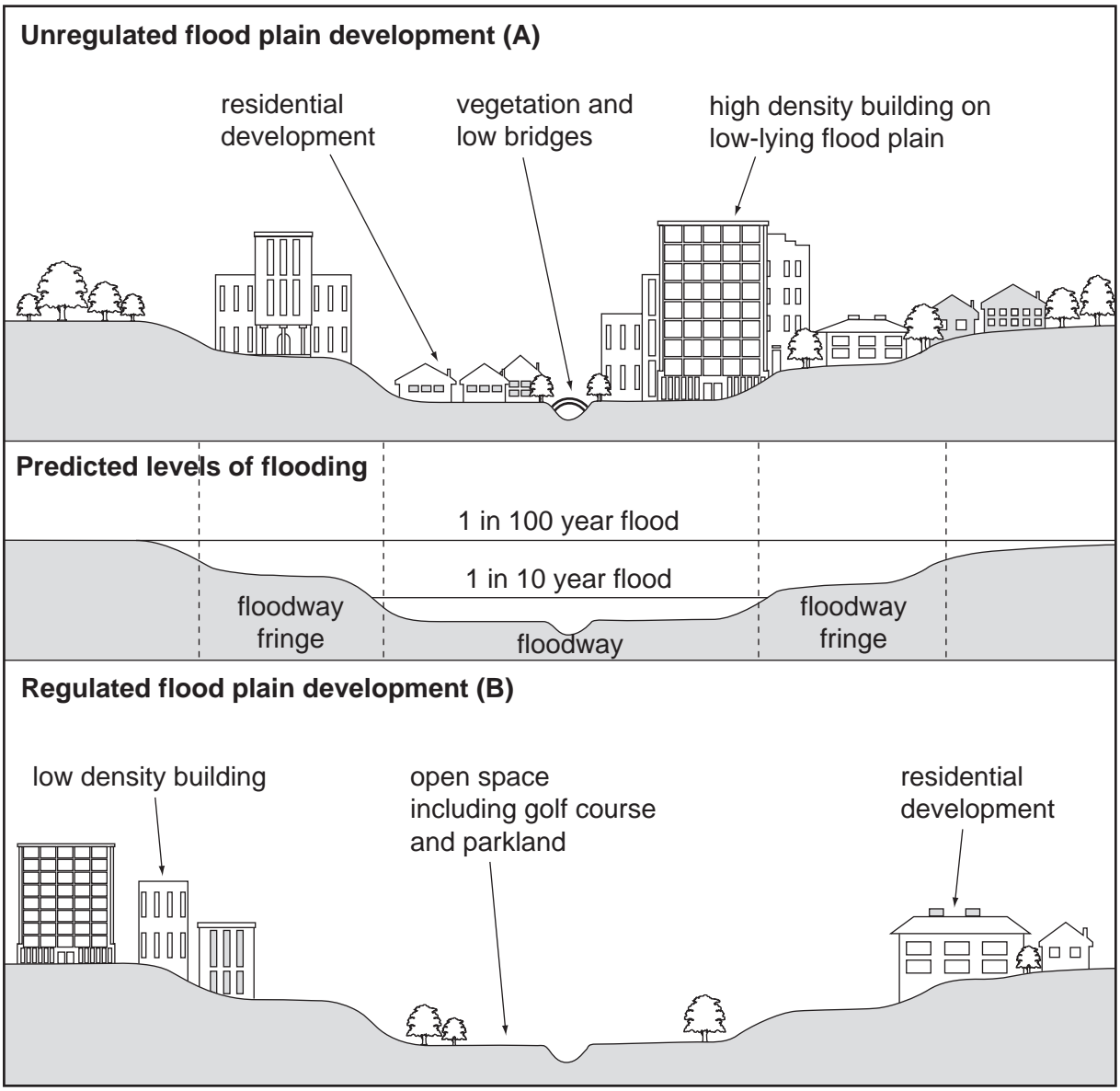

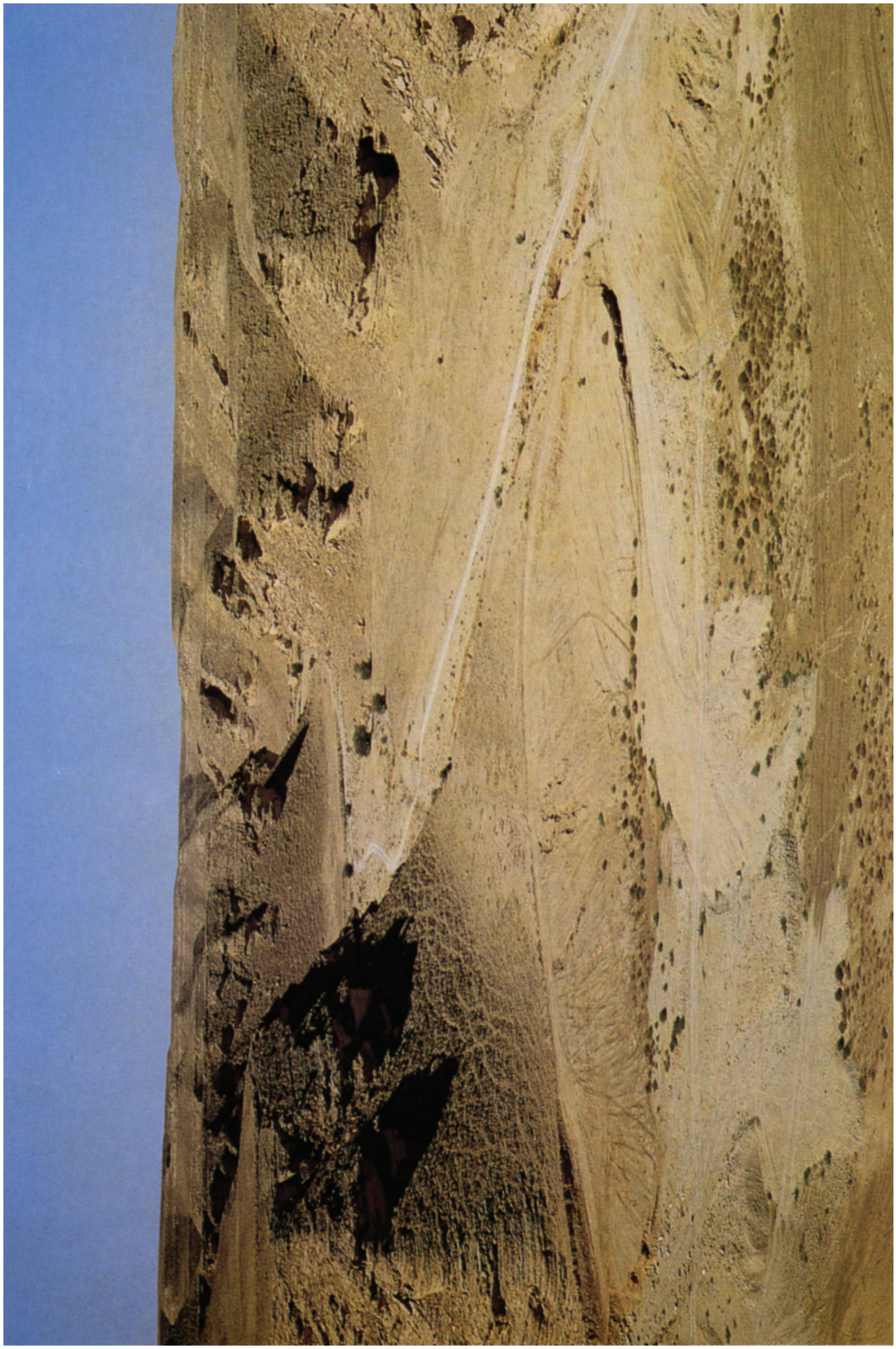

Photograph A for Question 8

Permission to reproduce items where third-party owned material protected by copyright is included has been sought and cleared where possible. Every reasonable effort has been made by the publisher (UCLES) to trace copyright holders, but if any items requiring clearance have unwittingly been included, the publisher will be pleased to make amends at the earliest possible opportunity.

University of Cambridge International Examinations is part of he Cambridge Assessment Group. Cambridge Assessment is the brand name of University of Cambridge Local Examinations Syndicate (UCLES), which is itself a department of the University of Cambridge.

© UCLES 2009